HO IMPARATO

CONTA GLI OGGETTI E SCRIVI IL NUMERO.

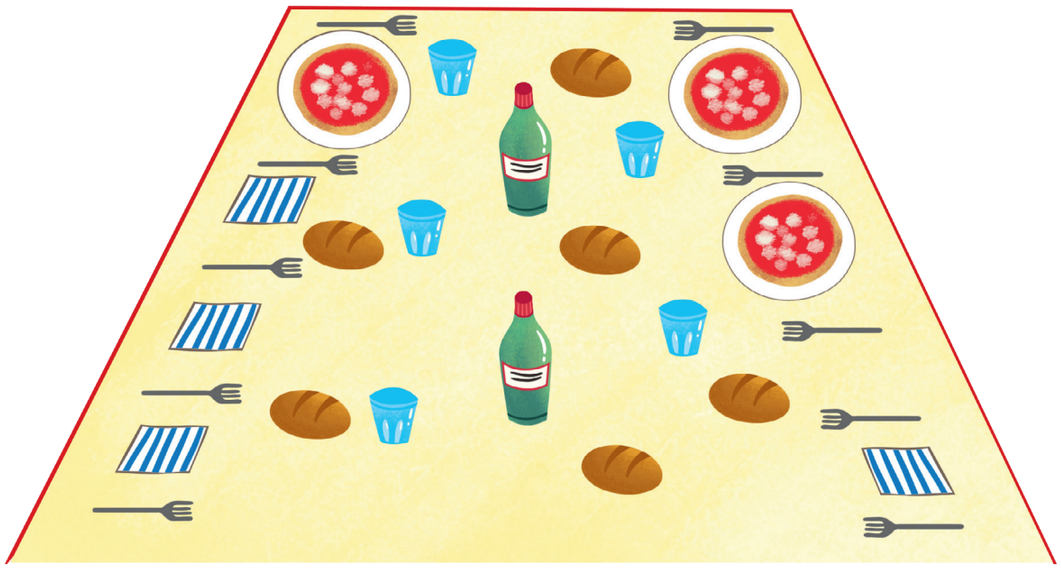

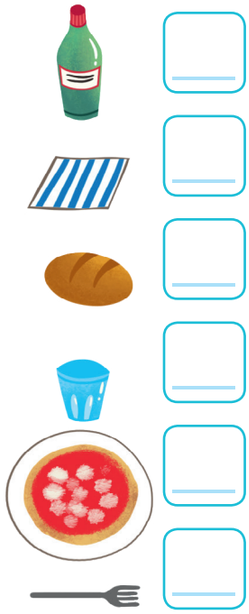

SCRIVI IL NUMERO DEGLI ELEMENTI E POI COMPLETA CON <, >, =.

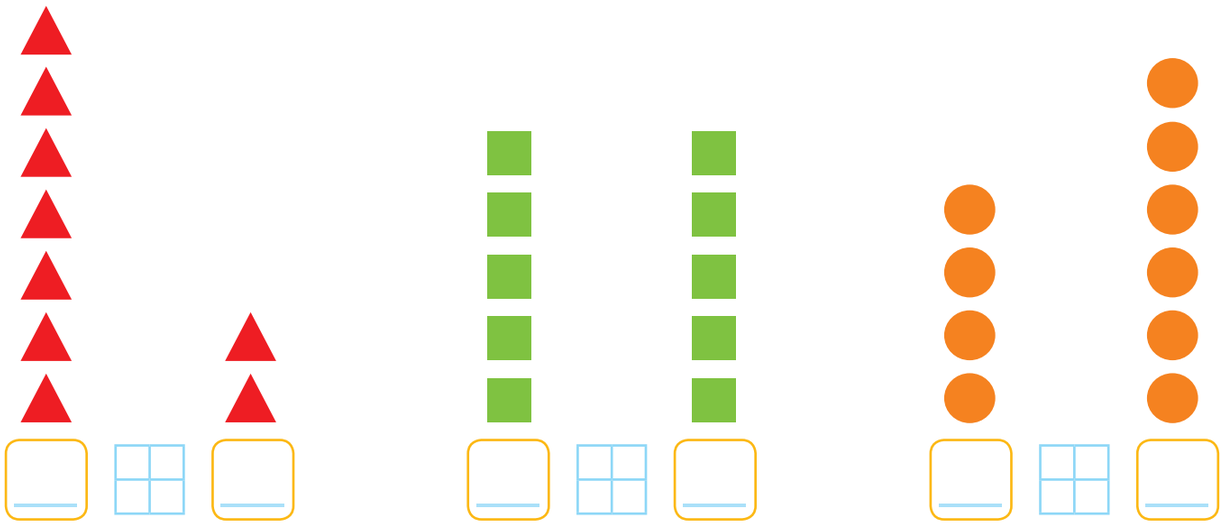

SCRIVI IL NUMERO **PRECEDENTE** E IL NUMERO **SUCCESSIVO**.

PRECEDENTE SUCCESSIVO

	5	

PRECEDENTE SUCCESSIVO

	9	

PRECEDENTE SUCCESSIVO

	3	

VERIFICA DELLE COMPETENZE DISCIPLINARI Leggere e scrivere i numeri naturali fino al 10, confrontarli e ordinarli.

© PEARSON ITALIA Mille scintille, Matematica 1, Marinella Molinari